

12/19

C3 1.1.2

I can extend a tile pattern and explain how to generalize the geometric description of the pattern.

---

1-9

Fig 2

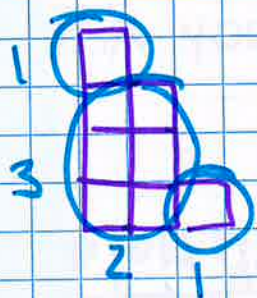


Fig 3


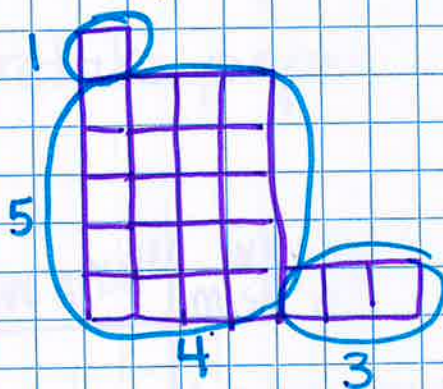


Fig 4



① Draw figures 1, 5, 6

② Describe how the pattern changes.

Fig 100

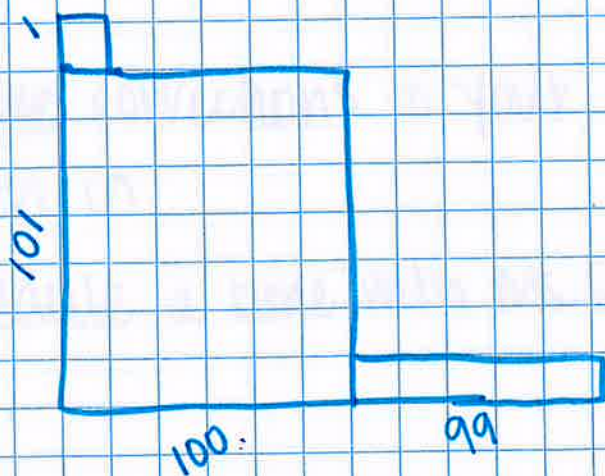


Fig x

